Tissue Identification Assignment

Name:_____ Per:_____

Fill in the tables below by identifying the name of the tissue, one location in the body, and its functions.

	Name of ET	Location in Body (1)	Functions
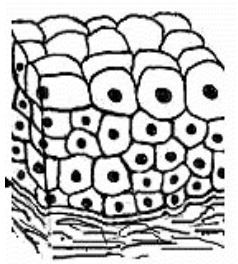			
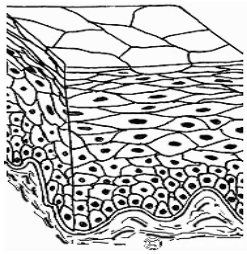			
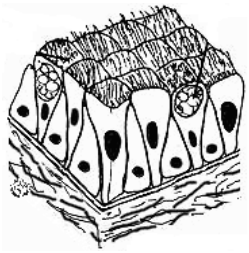			
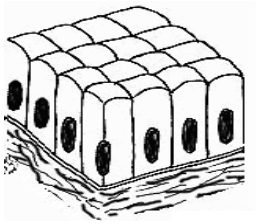			
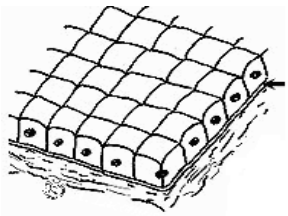			
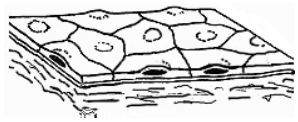			

Tissue Identification Assignment

Fibrous Connective Tissue

	Name of CT	Location in Body (1)	Functions
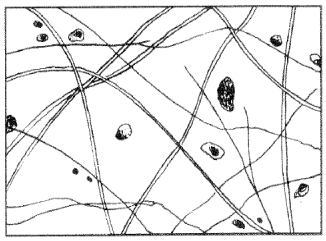			
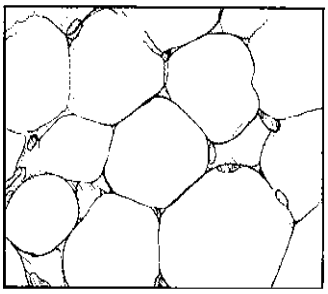			
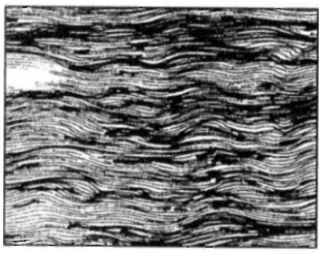			
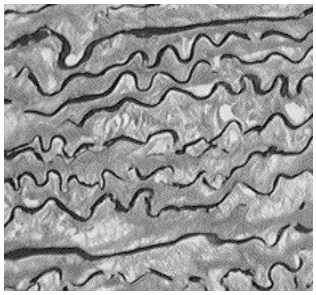			

Blood

	Name of CT	Location in Body (1)	Functions
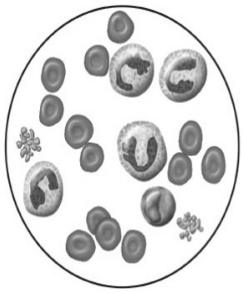			

Tissue Identification Assignment

Cartilage

	Name of CT	Location in Body (1)	Functions
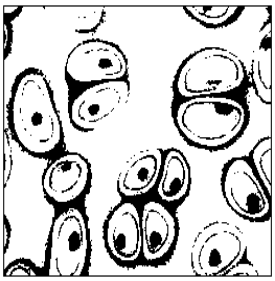			
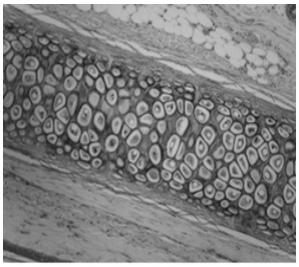			
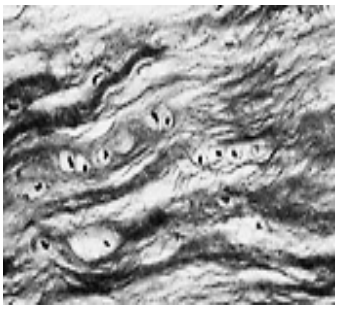			

Bone

	Name of CT	Location in Body (1)	Functions
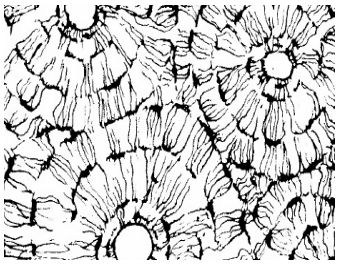			
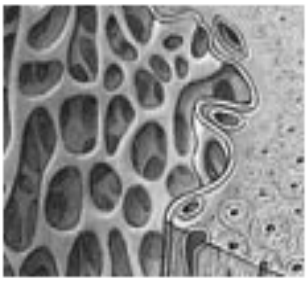			

Tissue Identification Assignment

Muscle

	Name of MT	Location in Body (1)	Functions
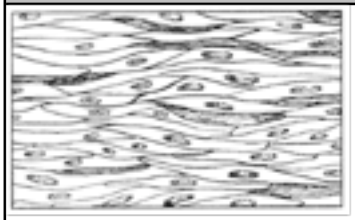			
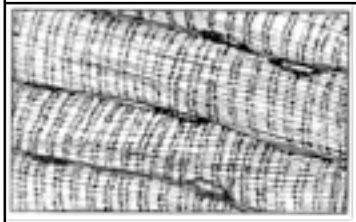			
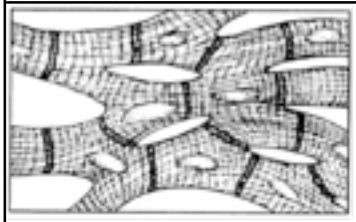			

Nerve

	Location in Body	Function
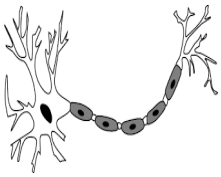		